# Basketball Scenarios

*Each graph shows the path of the ball during a play made in a basketball game. For each graph, come up with and record a scenario that the graph illustrates.*

**Graph** **Scenario**

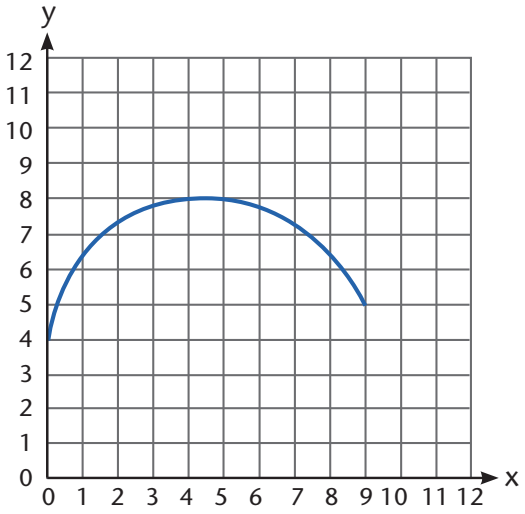


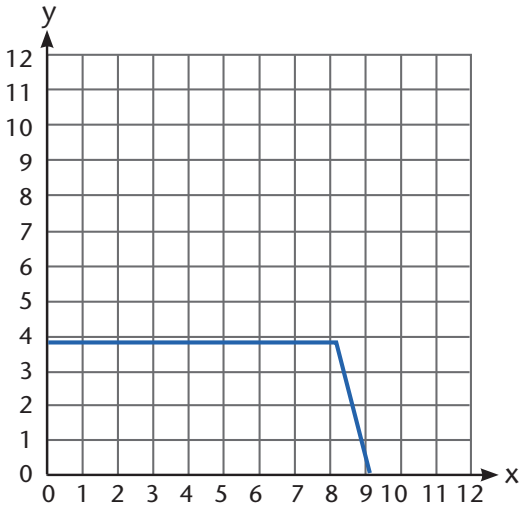

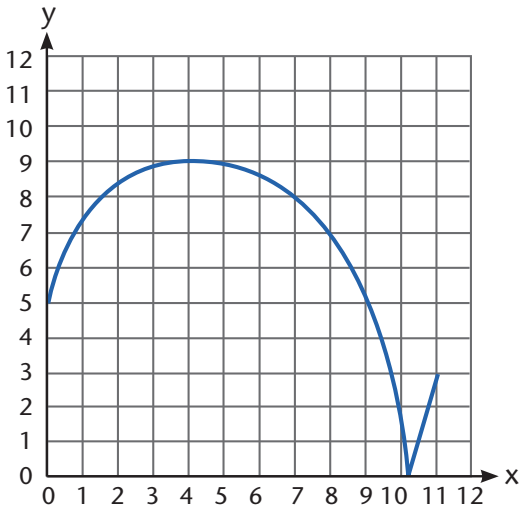

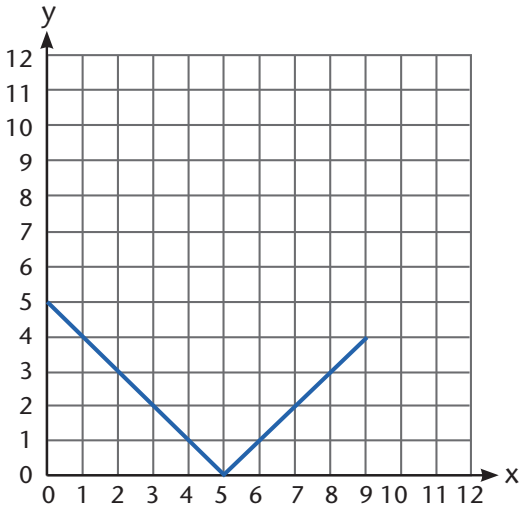

**Graph** **Scenario**